Cambridge International Examinations
Cambridge International General Certificate of Secondary Education

COMBINED SCIENCE **0653/02**

Paper 2 Multiple Choice (Extended) **For Examination from 2017**

SPECIMEN PAPER

45 minutes

Additional Materials: Multiple Choice Answer Sheet
Soft clean eraser
Soft pencil (type B or HB is recommended)

READ THESE INSTRUCTIONS FIRST

Write in soft pencil.
Do not use staples, paper clips, glue or correction fluid.
Write your name, Centre number and candidate number on the Answer Sheet in the spaces provided unless this has been done for you.
DO **NOT** WRITE IN ANY BARCODES.

There are **forty** questions on this paper. Answer **all** questions. For each question there are four possible answers **A**, **B**, **C** and **D**.
Choose the **one** you consider correct and record your choice in **soft pencil** on the separate Answer Sheet.

Read the instructions on the Answer Sheet very carefully.

Each correct answer will score one mark. A mark will not be deducted for a wrong answer.
Any rough working should be done in this booklet.
A copy of the Periodic Table is printed on page 18.
Electronic calculators may be used.

This document consists of **17** printed pages and **1** blank page.

© UCLES 2015

CAMBRIDGE
International Examinations

https://xtremepape.rs/

1

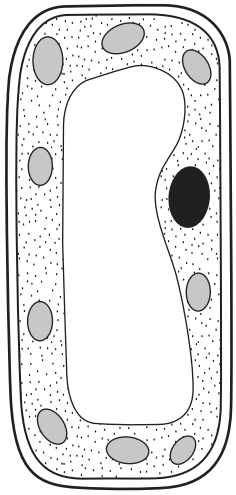

The width of the plant cell in the diagram is 30 mm when it is magnified by a microscope (magnification shown in brackets).

(×1000)

What is the actual width of the cell?

A 0.003 mm **B** 0.03 mm **C** 0.3 mm **D** 30 mm

2

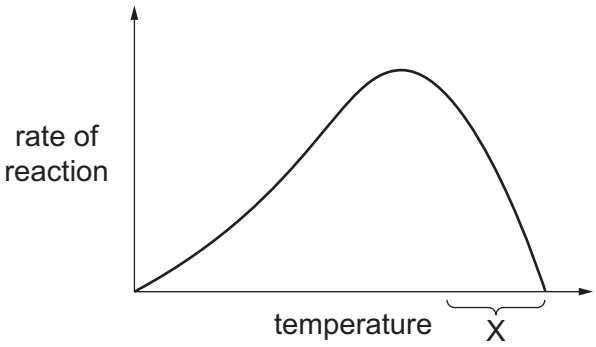

The graph shows how the rate of an enzyme-controlled reaction changes with temperature. What explains the shape of the graph within the temperature range marked X?

A The higher temperature breaks down the enzyme's substrate.

B The higher temperature changes the shape of the enzyme.

C The higher temperature decreases the kinetic energy of the enzyme.

D The higher temperature helps the enzyme to function as a biological catalyst.

© UCLES 2015

https://xtremepape.rs/

3 A healthy plant has been in the light. A leaf is taken from it, decolourised and then tested with iodine solution.

What colour does the iodine solution become?

A black

B brick red

C green

D pale blue

4 A man reduces the amount of salt, saturated fat and fibre in his diet.

How could these changes affect the risk of developing the following conditions?

	constipation	coronary heart disease	obesity
A	reduced risk	increased risk	reduced risk
B	reduced risk	reduced risk	increased risk
C	increased risk	reduced risk	reduced risk
D	increased risk	increased risk	increased risk

5

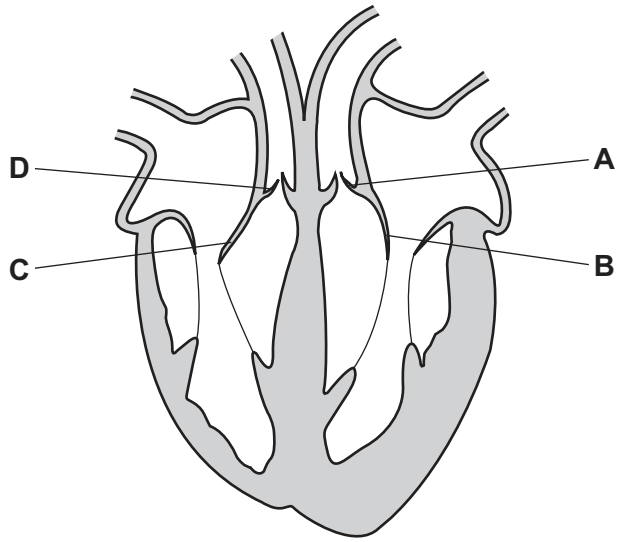

The diagram shows a section through the human heart.

Which structure is the tricuspid valve?

https://xtremepape.rs/

6 The table shows some of the features of respiration.

Which row in the table is correct for aerobic respiration?

	amount of energy released per glucose molecule	occurs when oxgyen is present	releases carbon dioxide
A	high	yes	always
B	low	yes	sometimes
C	high	no	sometimes
D	low	no	always

7 One of the effects of tobacco smoke on the gas exchange system is that haemoglobin carries oxygen around the body less efficiently.

Which component of tobacco smoke is responsible for this effect?

A carbon monoxide

B nicotine

C smoke particles

D tar

8

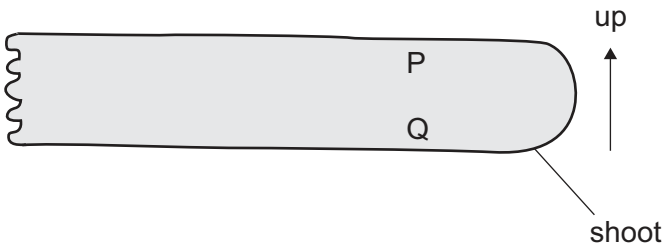

The diagram shows a plant that has been placed on its side. The shoot begins to grow upwards.

What causes the shoot to grow upwards?

A less auxin present at P and increased cell elongation at P

B more auxin present at P and increased cell elongation at P

C less auxin present at Q and increased cell elongation at Q

D more auxin present at Q and increased cell elongation at Q

https://xtremepape.rs/

9

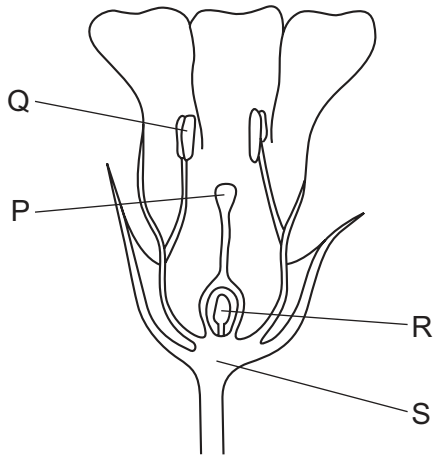

The diagram shows a section through a flower.

In which parts of the flower are pollen grains produced and received?

	pollen grains produced	pollen grains received
A	P	S
B	Q	P
C	R	Q
D	S	R

10 Which row in the table correctly describes a female gamete compared with a male gamete?

	size	number produced	mobility
A	larger	greater	more mobile
B	larger	fewer	less mobile
C	smaller	greater	less mobile
D	smaller	fewer	more mobile

https://xtremepape.rs/

11

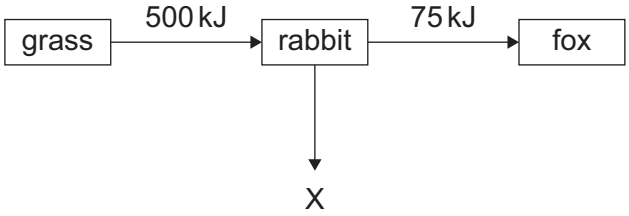

A food chain is shown below. The numbers show the amount of energy, measured in kJ, that passes from one organism to another.

Calculate how much energy is lost from this food chain at X.

A 25 kJ **B** 75 kJ **C** 425 kJ **D** 575 kJ

12

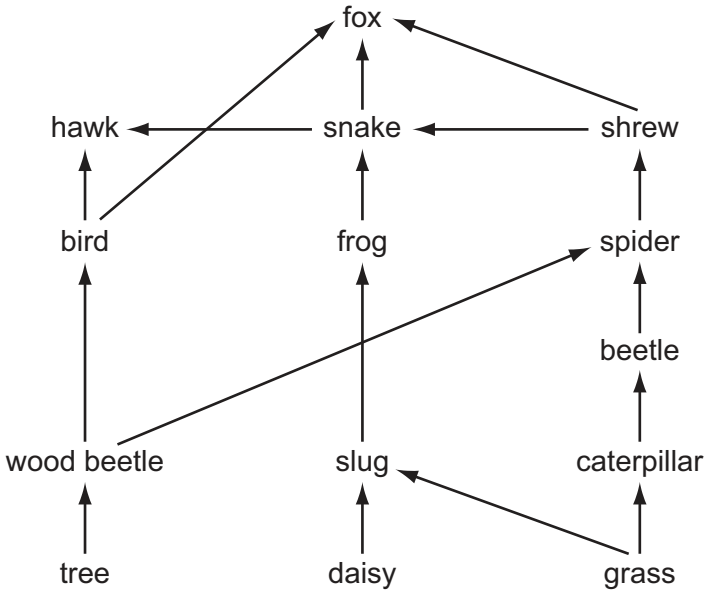

The diagram shows a food web.

How many types of consumer and how many types of producer are shown in this food web?

	types of consumer	types of producer
A	3	3
B	3	14
C	11	3
D	11	14

https://xtremepape.rs/

13 Which of these measures helps to reduce the effects of acid rain?

A avoiding the use of non-recyclable plastics

B reducing methane emissions in industry and agriculture

C removing sulfur dioxide from power station waste gases

D using alkaline fertilisers on fields

14 Which method of separation can be used to obtain pure water from aqueous potassium chloride?

A chromatography

B crystallisation

C distillation

D filtration

15 Which row in the table correctly describes the four substances?

	air	brass	iron	sodium chloride
A	compound	compound	element	mixture
B	compound	element	mixture	mixture
C	mixture	mixture	element	compound
D	element	mixture	compound	element

16 Magnesium fluoride, MgF_2, is an ionic compound.

What are the electronic structures of the magnesium ion and the fluoride ion?

	magnesium ion	fluoride ion
A	2,8	2,6
B	2,8	2,8
C	2,8,1	2,6
D	2,8,1	2,8

https://xtremepape.rs/

17 What is the dot-and-cross diagram for ethene?

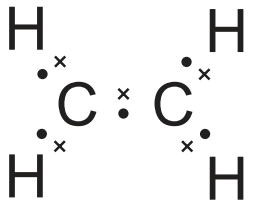

A

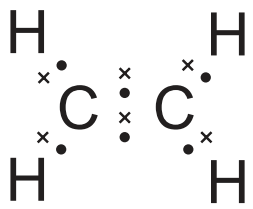

B

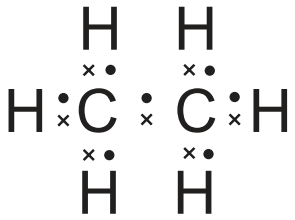

C

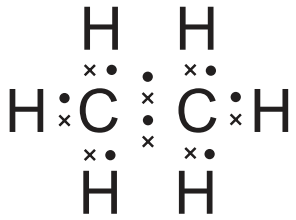

D

18 Hexane, C_6H_{14}, burns in an excess of oxygen, forming carbon dioxide and water.

What is the equation for this reaction?

A $C_6H_{14} + 9O_2 \rightarrow 6CO_2 + 7H_2O$

B $C_6H_{14} + 19O_2 \rightarrow 12CO_2 + 14H_2O$

C $2C_6H_{14} + 19O_2 \rightarrow 6CO_2 + 7H_2O$

D $2C_6H_{14} + 19O_2 \rightarrow 12CO_2 + 14H_2O$

https://xtremepape.rs/

19

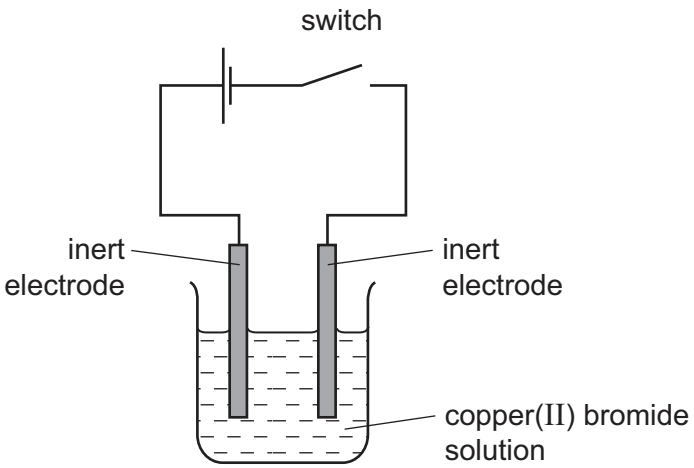

Copper(II) bromide solution can be electrolysed in the same way as copper(II) chloride solution.

Which row in the table correctly describes the products at the electrodes?

	product at anode	product at cathode
A	brown liquid	brown-red solid
B	brown-red solid	brown liquid
C	colourless gas	brown-red solid
D	silvery solid	colourless gas

20 Which statement describes an endothermic reaction?

A Chemical energy is transformed to heat energy and the temperature decreases.

B Chemical energy is transformed to heat energy and the temperature increases.

C Heat energy is transformed to chemical energy and the temperature decreases.

D Heat energy is transformed to chemical energy and the temperature increases.

https://xtremepape.rs/

21

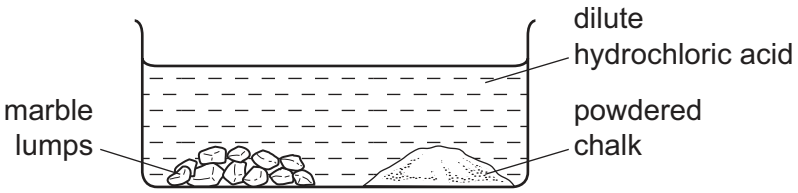

Marble and chalk are two forms of calcium carbonate.

The diagram shows equal masses of lumps of marble and powdered chalk placed in dilute hydrochloric acid.

The marble takes longer than the chalk to dissolve in the acid.

Why is this?

A Marble is more reactive than chalk.

B Marble is more soluble than chalk.

C The marble has the smaller surface area.

D The marble is more basic.

22 Metal X reacts rapidly with cold water.

Metal Y does not react with dilute hydrochloric acid.

Metal Y is obtained from its oxide by heating the oxide with carbon.

Which row in the table shows the more reactive metal and the type of reaction that metal Y oxide undergoes when it is heated with carbon?

	more reactive metal	type of reaction of metal oxide
A	X	oxidation
B	X	reduction
C	Y	oxidation
D	Y	reduction

https://xtremepape.rs/

23 The table shows the properties of four substances.

Which substance is an alkali?

	solubility in water	reaction with an acid
A	insoluble	reacts
B	insoluble	does not react
C	soluble	reacts
D	soluble	does not react

24 Which row in the table describes the physical state of some of the Group VII elements at room temperature?

	chlorine	bromine	iodine
A	gas	gas	liquid
B	gas	liquid	solid
C	liquid	liquid	gas
D	liquid	solid	solid

25 P, Q, R and S are four metals.

P reacts rapidly with dilute acid, but it slowly forms bubbles of gas in cold water.

S reacts slowly with dilute acid, but it displaces Q from an aqueous solution of its salt.

R reacts rapidly with cold water.

What is the order of reactivity of the metals?

	least reactive ⟶ most reactive			
A	Q	S	P	R
B	R	P	S	Q
C	R	S	P	Q
D	S	Q	P	R

https://xtremepape.rs/

26 Which row in the table describes the method of extraction of aluminium, and the reason for using this method?

	method of extraction	reason
A	heat with carbon	aluminium is less reactive than carbon
B	heat with carbon	aluminium is more reactive than carbon
C	electrolysis	aluminium is more reactive than carbon
D	electrolysis	aluminium is resistant to corrosion

27 Petroleum is separated by fractional distillation.

Which row in the table describes the properties of the compounds collected at the top of the fractionating column?

	boiling point	molecular size	intermolecular forces
A	high	large	strong
B	high	small	weak
C	low	large	strong
D	low	small	weak

28

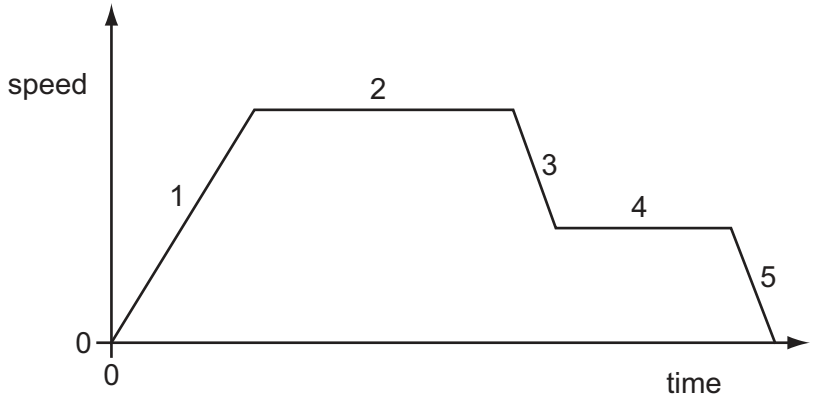

The speed / time graph for a car journey is shown.

During which two parts of the journey is the car moving at constant speed?

A 1 and 3 **B** 1 and 5 **C** 2 and 4 **D** 3 and 5

https://xtremepape.rs/

29 The strength of the gravitational field on the Moon is less than the strength of the gravitational field on Earth.

An object has mass *M* and weight *W* on the Moon.

What is the mass and the weight of the object on Earth?

	mass	weight
A	more than *M*	*W*
B	more than *M*	more than *W*
C	*M*	*W*
D	*M*	more than *W*

30 The equation for Hooke's Law relates the extension of a spring to the load applied to it.

In an experiment, loads are applied to a spring and the spring extends. The table shows the results.

load/N	0	12	24	36	48	60	72
length of spring/cm	15	18	21	24	27	31	36

What is the value of the constant *k* for this spring, and has the spring been loaded past its limit of proportionality?

	spring constant *k* N / cm	loaded past limit of proportionality?
A	0.67	no
B	0.67	yes
C	4.0	no
D	4.0	yes

31

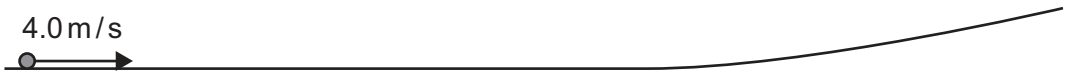

A ball rolls along a frictionless, horizontal track at a speed of 4.0 m / s. It reaches a sloping section of the track and continues to roll up the slope.

What is the maximum vertical height that the ball reaches up the slope?

The acceleration of free fall *g* is 10 m / s^2.

A 0.20 m **B** 0.40 m **C** 0.80 m **D** 2.5 m

https://xtremepape.rs/

32 A gas is trapped in a sealed container of constant volume. The gas is heated.

What effect does this have on the gas molecules?

A The average distance between the molecules increases.

B The average mass of the molecules increases.

C The molecules expand.

D The molecules move more quickly.

33 Benzene and glycerine are two substances.

The table shows the melting point and the boiling point of benzene and of glycerine.

	melting point / °C	boiling point / °C
benzene	5.4	80
glycerine	18	290

At which temperature will both benzene and glycerine be liquid?

A 10 °C **B** 50 °C **C** 100 °C **D** 150 °C

34

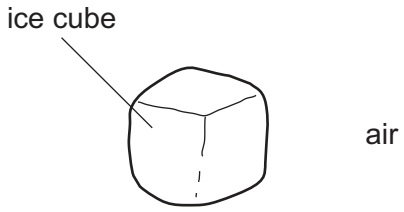

The diagram shows an ice cube surrounded by air. The ice cube cools the air around it. This cooling changes the density of the air and causes the air to move.

Which row in the table shows the change in density of the air and the direction in which the air moves?

	density change	direction of movement
A	decreases	downwards
B	decreases	upwards
C	increases	downwards
D	increases	upwards

https://xtremepape.rs/

35 A water wave with a wavelength of 2.0 cm moves a distance of 900 cm in 1.0 minute.

What is its frequency?

A 7.5 Hz **B** 30 Hz **C** 450 Hz **D** 1800 Hz

36 Which electromagnetic waves are found immediately either side of the visible region of the electromagnetic spectrum?

A infra-red and ultra-violet

B microwaves and infra-red

C microwaves and X-rays

D ultra-violet and X-rays

37

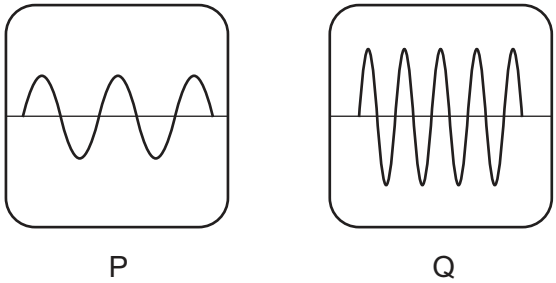

Two sound waves, P and Q, are displayed on an oscilloscope. The settings on the oscilloscope are the same for P and Q.

Which statement correctly compares the pitch and the loudness of the two sounds?

A P has a higher pitch and is louder than Q.

B P has a higher pitch and is quieter than Q.

C P has a lower pitch and is louder than Q.

D P has a lower pitch and is quieter than Q.

38 Sound travels in liquids and solids.

Which row in the table shows the approximate speed of sound in a liquid, and the approximate speed of sound in a solid?

	speed in liquid m/s	speed in solid m/s
A	340	340
B	340	1500
C	1500	5000
D	5000	1500

https://xtremepape.rs/

39

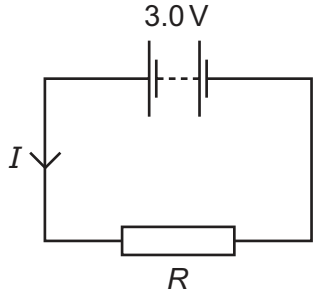

The circuit shows a current I in a resistor of resistance R.

Which row in the table shows possible pairs of values of I and R?

	I/A	R/Ω
A	1.5	1.5
B	1.5	2.0
C	6.0	2.0
D	4.0	12.0

40

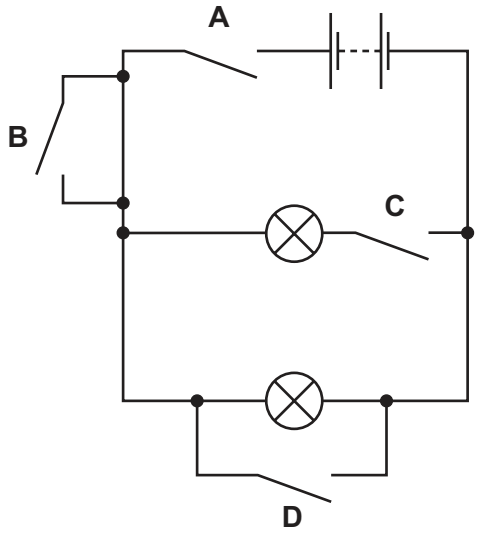

The circuit shown contains four labelled switches.

When all the switches are closed, one switch can be opened without affecting the brightness of either lamp.

Which switch is this?

https://xtremepape.rs/

BLANK PAGE

https://xtremepape.rs/

Key

atomic number
atomic symbol
name
relative atomic mass

Group																	
I	II											III	IV	V	VI	VII	VIII
							1 H hydrogen 1										2 He helium 4
3 Li lithium 7	4 Be beryllium 9											5 B boron 11	6 C carbon 12	7 N nitrogen 14	8 O oxygen 16	9 F fluorine 19	10 Ne neon 20
11 Na sodium 23	12 Mg magnesium 24											13 Al aluminium 27	14 Si silicon 28	15 P phosphorus 31	16 S sulfur 32	17 Cl chlorine 35.5	18 Ar argon 40
19 K potassium 39	20 Ca calcium 40	21 Sc scandium 45	22 Ti titanium 48	23 V vanadium 51	24 Cr chromium 52	25 Mn manganese 55	26 Fe iron 56	27 Co cobalt 59	28 Ni nickel 59	29 Cu copper 64	30 Zn zinc 65	31 Ga gallium 70	32 Ge germanium 73	33 As arsenic 75	34 Se selenium 79	35 Br bromine 80	36 Kr krypton 84
37 Rb rubidium 85	38 Sr strontium 88	39 Y yttrium 89	40 Zr zirconium 91	41 Nb niobium 93	42 Mo molybdenum 96	43 Tc technetium –	44 Ru ruthenium 101	45 Rh rhodium 103	46 Pd palladium 106	47 Ag silver 108	48 Cd cadmium 112	49 In indium 115	50 Sn tin 119	51 Sb antimony 122	52 Te tellurium 128	53 I iodine 127	54 Xe xenon 131
55 Cs caesium 133	56 Ba barium 137	57–71 lanthanoids	72 Hf hafnium 178	73 Ta tantalum 181	74 W tungsten 184	75 Re rhenium 186	76 Os osmium 190	77 Ir iridium 192	78 Pt platinum 195	79 Au gold 197	80 Hg mercury 201	81 Tl thallium 204	82 Pb lead 207	83 Bi bismuth 209	84 Po polonium –	85 At astatine –	86 Rn radon –
87 Fr francium –	88 Ra radium –	89–103 actinoids	104 Rf rutherfordium –	105 Db dubnium –	106 Sg seaborgium –	107 Bh bohrium –	108 Hs hassium –	109 Mt meitnerium –	110 Ds darmstadtium –	111 Rg roentgenium –	112 Cn copernicium –		114 Fl flerovium –		116 Lv livermorium –		

lanthanoids	57 La lanthanum 139	58 Ce cerium 140	59 Pr praseodymium 141	60 Nd neodymium 144	61 Pm promethium –	62 Sm samarium 150	63 Eu europium 152	64 Gd gadolinium 157	65 Tb terbium 159	66 Dy dysprosium 163	67 Ho holmium 165	68 Er erbium 167	69 Tm thulium 169	70 Yb ytterbium 173	71 Lu lutetium 175
actinoids	89 Ac actinium –	90 Th thorium 232	91 Pa protactinium 231	92 U uranium 238	93 Np neptunium –	94 Pu plutonium –	95 Am americium –	96 Cm curium –	97 Bk berkelium –	98 Cf californium –	99 Es einsteinium –	100 Fm fermium –	101 Md mendelevium –	102 No nobelium –	103 Lr lawrencium –

The volume of one mole of any gas is 24 dm^3 at room temperature and pressure (r.t.p.)

Permission to reproduce items where third-party owned material protected by copyright is included has been sought and cleared where possible. Every reasonable effort has been made by the publisher (UCLES) to trace copyright holders, but if any items requiring clearance have unwittingly been included, the publisher will be pleased to make amends at the earliest possible opportunity.

Cambridge International Examinations is part of the Cambridge Assessment Group. Cambridge Assessment is the brand name of University of Cambridge Local Examinations Syndicate (UCLES), which is itself a department of the University of Cambridge.

© UCLES 2015

https://xtremepape.rs/